Reasoning about 3D shapes

1

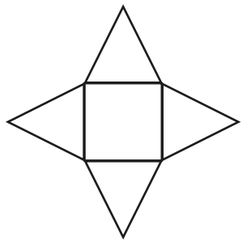

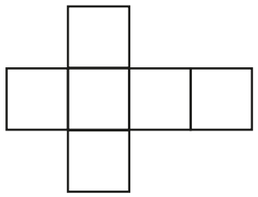

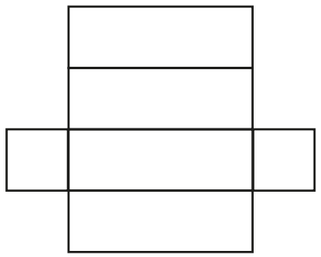

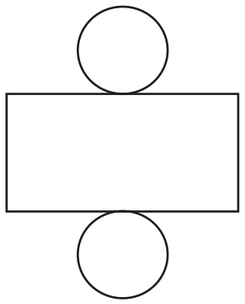

Match the net to the correct label.

cube

cylinder

square-based pyramid

cuboid

2 Complete the sentences.

a) The faces of a _____ are all square.

b) A square-based pyramid has ☐ triangular faces and ☐ square face.

c) The net of a _____ is made up of 2 circles and a rectangle.

3

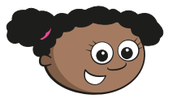

The net of a cuboid is made up of 4 rectangles and 2 squares.

Whitney

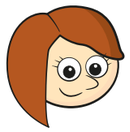

The net of a cuboid is made up of 6 rectangles.

Rosie

Who do you agree with? Circle your answer.

Whitney **Rosie** **both of them**

Explain your reasons.

_____

_____

© White Rose Maths 2020

4

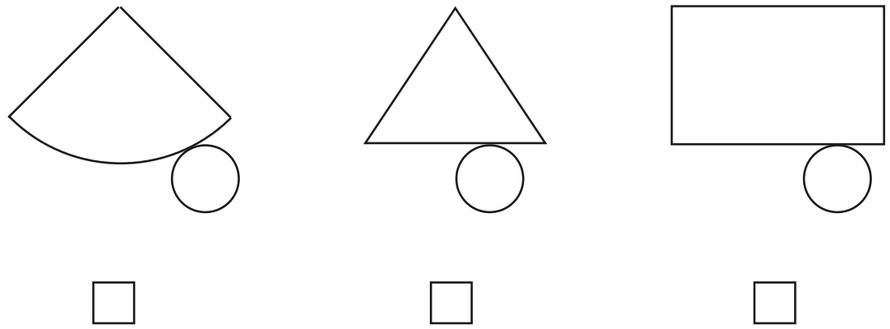

Tick the diagram that is the net of a cone.

Compare answers with a partner.

5

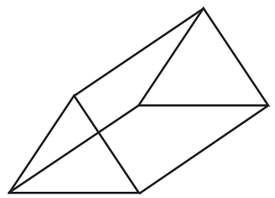

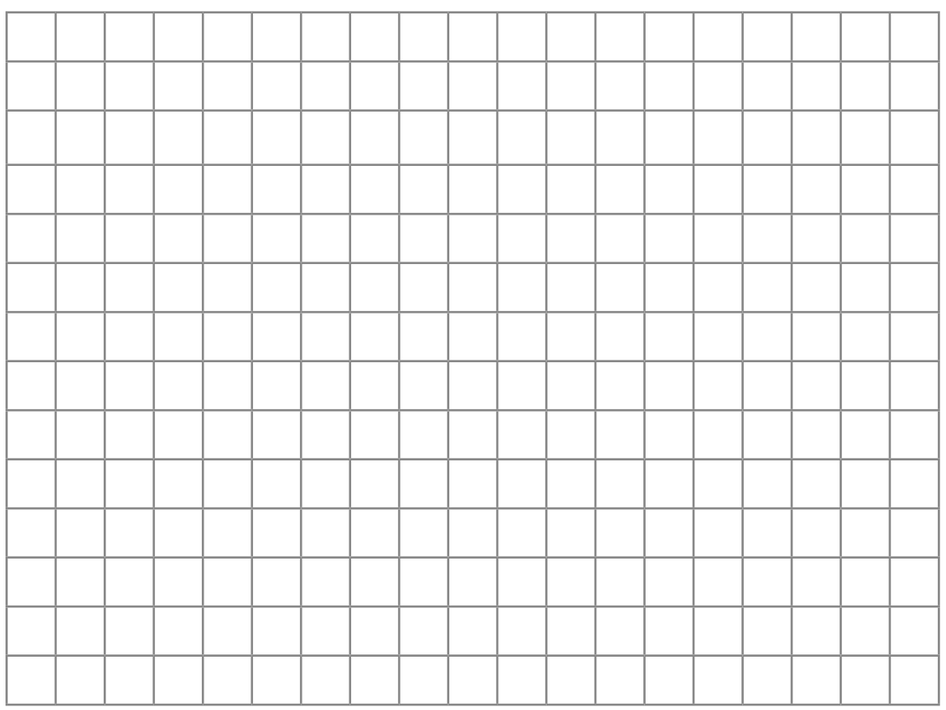

Draw the net for a triangular prism on the squared grid.

6

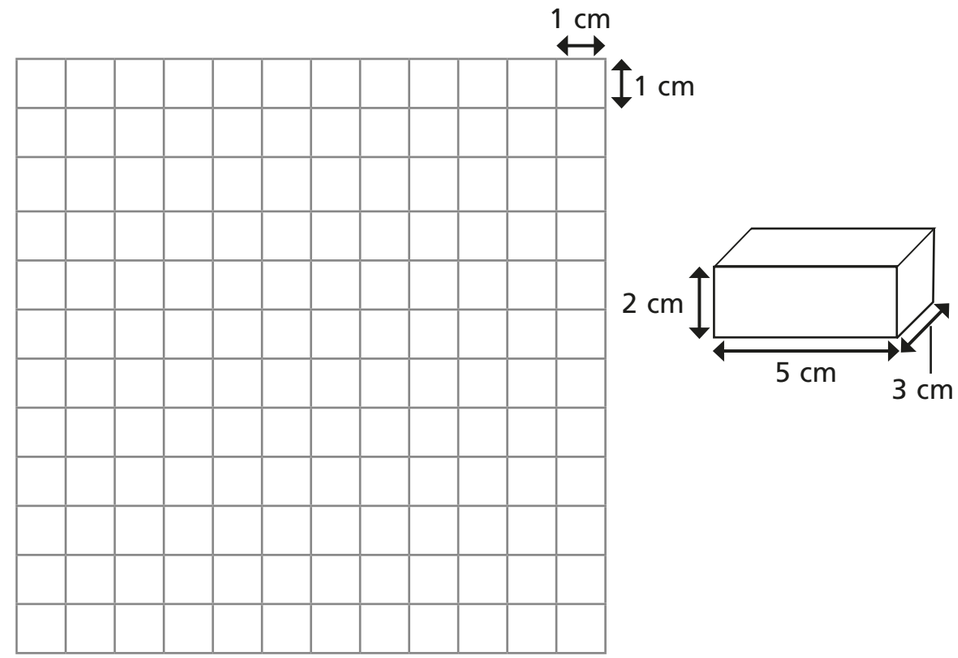

Draw an **accurate** net for this cuboid on the squared grid.

7

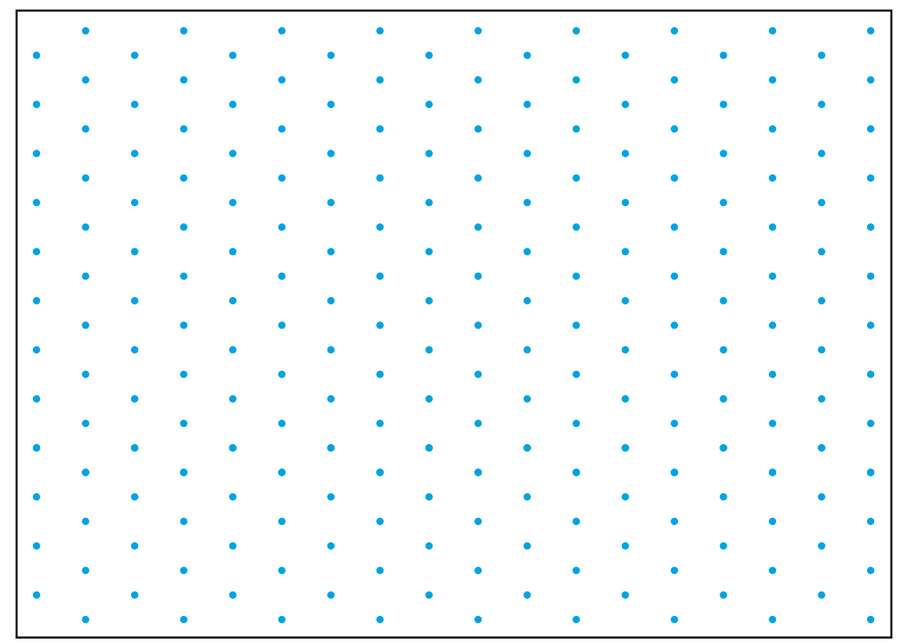

Draw two different cuboids on the isometric paper.

© White Rose Maths 2020